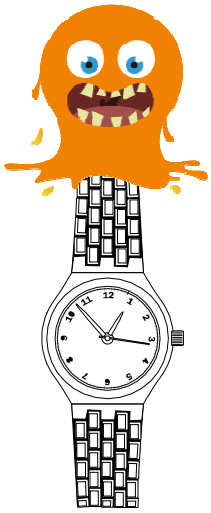

Telling the Time

Pack 1

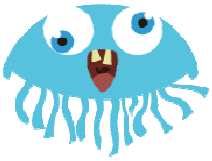

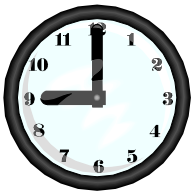

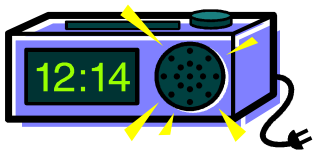

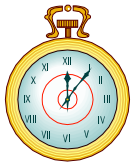

Telling the Time Pack 1

This pack has been created to help children learn to read and write the time.

It allows children to practise telling the time using an analogue clock and digital clock.

Progression has been incorporated into this pack, as well as opportunities to practise and revise what has already been learnt.

Tracking Progress

Keep track of progress using the Progress Tracker.
Your child can think about how they found the work and colour in the appropriate face.

I am confident with this.

I found some parts hard.

I found this difficult, I need more practice.

Keep the Copyright monster happy!
Thank you for purchasing this pack from Teach My Kids.
By purchasing this pack you agree to the following:
The contents of this pack may be used for personal use, or in the classroom by the person who originally purchased this pack only.
You must not host, reproduce or share this pack with others in any form. No part of this pack can be edited or altered. This pack may not be used for commercial purposes or sold in any way.
If you have found this pack useful, please feel free to let others know about www.teachmykids.co.uk

Contents

	Page Number
Make Your Own Clock	3
Minutes in an hour	4
o'clock	5
half past	7
quarter past	9
quarter to	11
quarter past, half past, quarter to	13
Answers	16

Minutes in an Hour

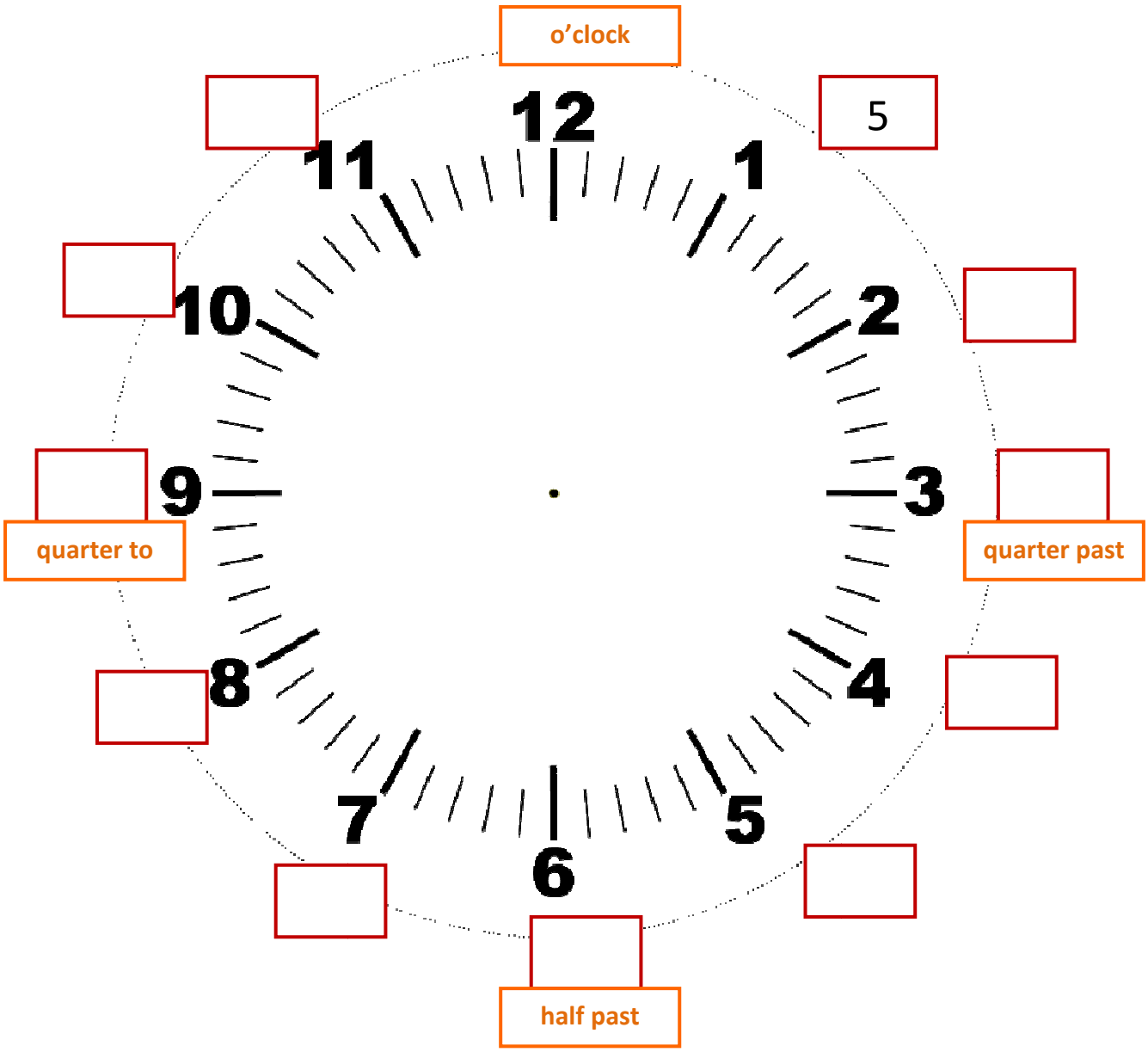

Count in fives to fill in the missing numbers.

0 5 __ __ __ __ __ __ __ __ __ __ __

Fill in the missing minutes using the numbers above.

How many minutes on an hour? ____

How many minutes in half an hour? ____

How many minutes in quarter of an hour? ____

How many minutes in 3 quarters of an hour? ____

How many minutes past would it be if the big hand was on:

2 - 10 minutes past **7** - ____minutes past **5** - ____ minutes past **10** - ____ minutes past

Time – o'clock (1)

Write the time shown on the clocks in two ways.

1.

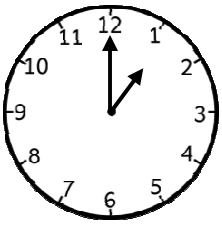

1:00

1 o'clock

2.

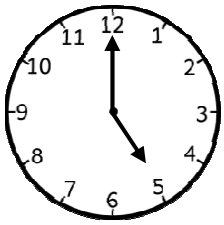

:

3.

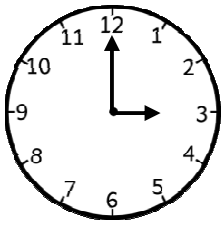

:

4.

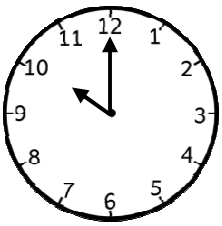

:

5.

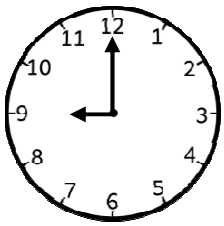

:

6.

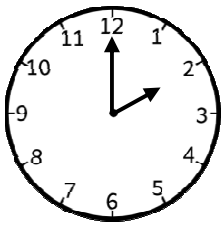

:

7.

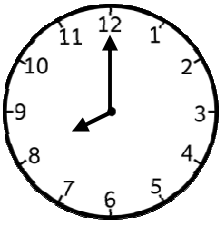

:

8.

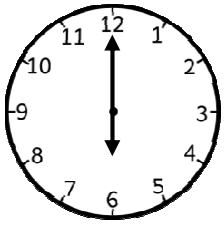

:

9.

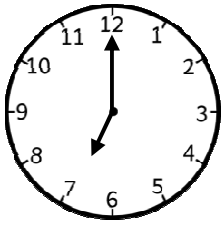

:

10.

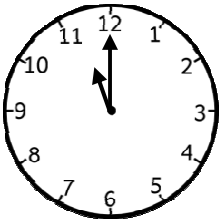

:

11.

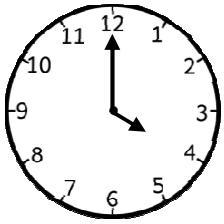

:

12.

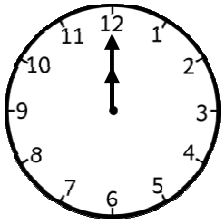

:

Time – o' clock (2)

Show the time on the clock. Remember: a big arrow for minutes, a small arrow for hours.

1.

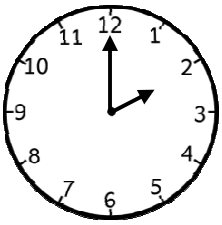

2:00

2 o'clock

2.

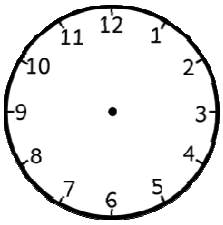

5:00

5 o'clock

3.

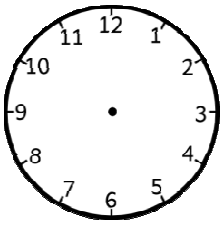

7:00

7 o'clock

4.

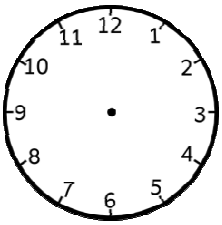

3:00

3 o'clock

.

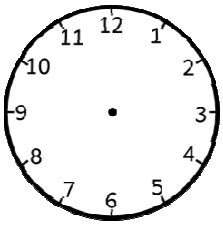

6:00

6 o'clock

6.

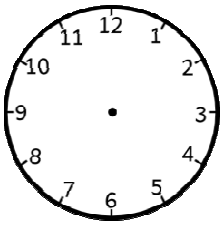

1:00

1 o'clock

.

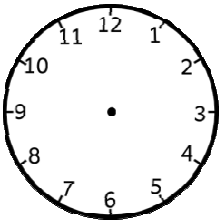

12:00

12 o'clock

8.

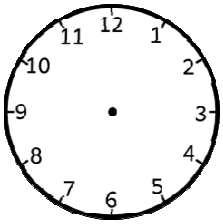

4:00

4 o'clock

9.

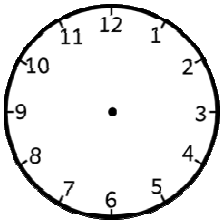

9:00

9 o'clock

10.

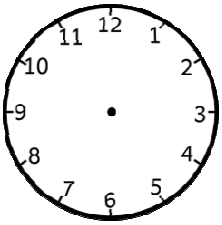

3:00

3 o'clock

11.

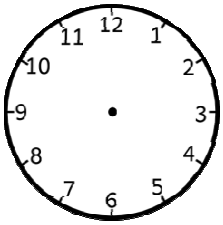

8:00

8 o'clock

12.

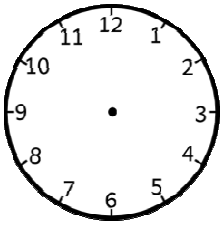

11:00

11 o'clock

©Copyright Teach My Kids

Time – half past (1)

Write the time shown on the clocks in two ways.

1.

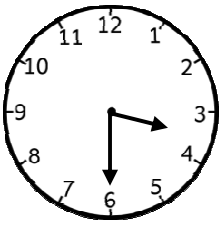

3:30

half past 3

2.

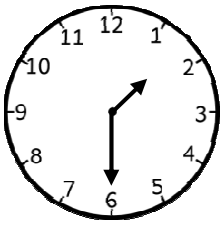

:

3.

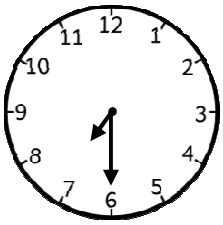

:

4.

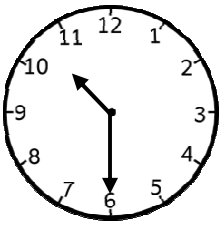

:

5.

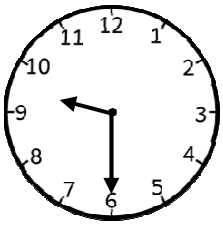

:

6.

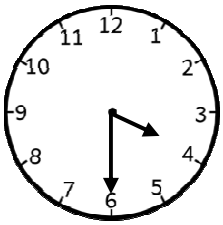

:

7.

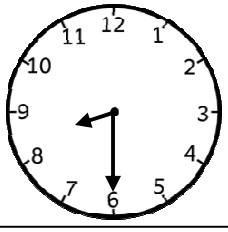

:

8.

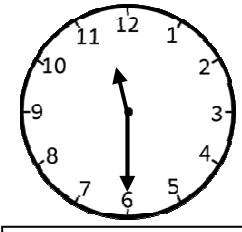

:

9.

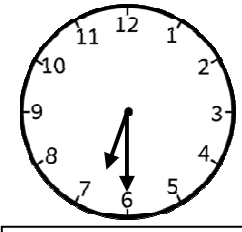

:

10.

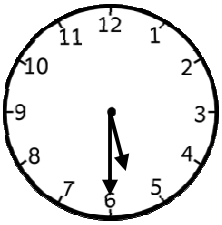

:

11.

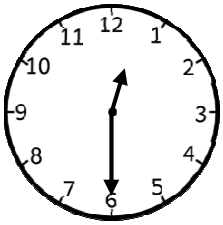

:

12.

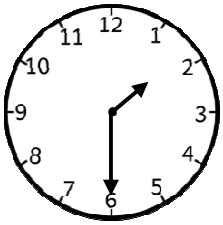

:

Time – half past (2)

Show the time on the clock. Remember: a big arrow for minutes, a small arrow for hours.

1.

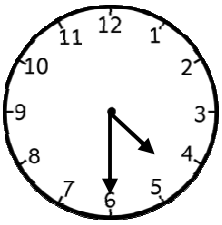

4:30

half past 4

2.

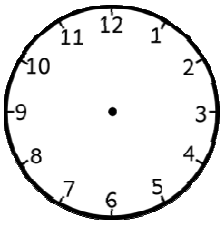

7:30

half past 7

3.

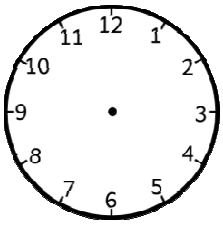

10:30

half past 10

4.

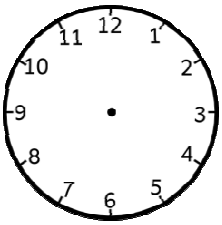

3:30

half past 3

5.

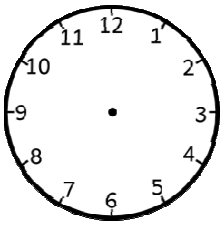

5:30

half past 5

6.

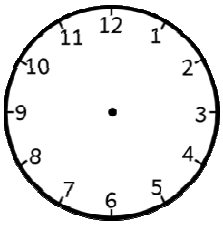

6:30

half past 6

7.

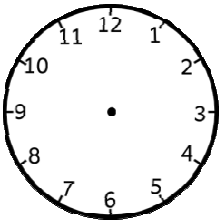

2:30

half past 2

8.

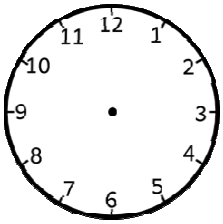

8:30

half past 8

9.

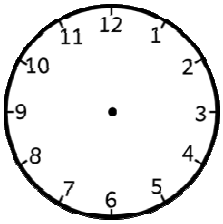

12:30

half past 12

10.

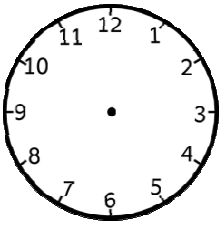

11:30

half past 11

11.

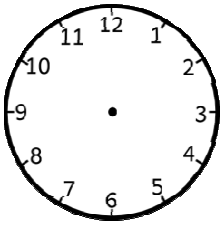

1:30

half past 1

12.

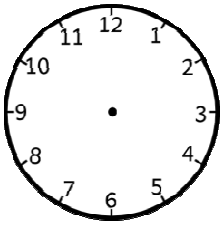

9:30

half past 9

Time – quarter past (1)

Write the time shown on the clocks in two ways.

1.

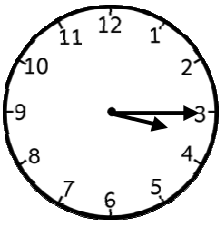

4:15

quarter past 4

2.

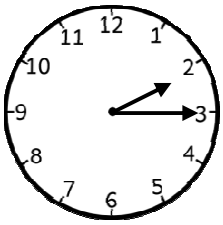

:

3.

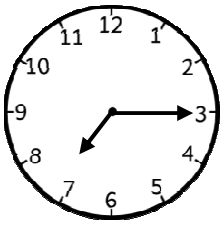

:

4.

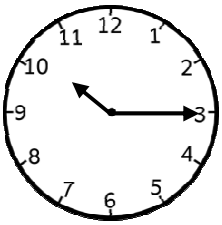

:

5.

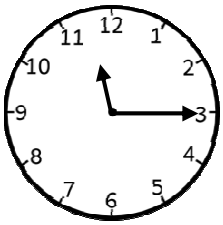

:

6.

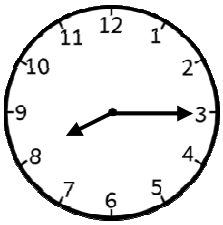

:

7.

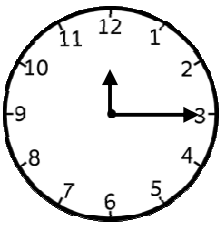

:

8.

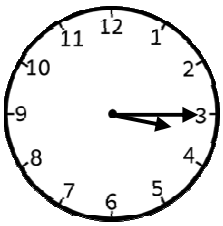

:

9.

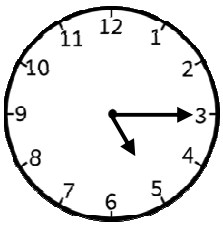

:

10.

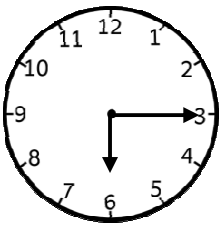

:

11.

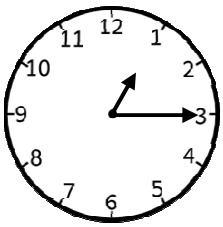

:

12.

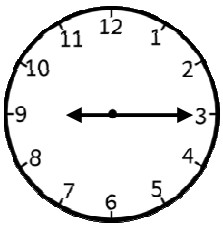

:

Answers

Time – o'clock (1)

1) 1:00 1 o'clock 2) 5:00 5 o'clock 3) 3:00 3 o'clock 4) 10:00 10 o'clock 5) 9:00 9 o'clock 6) 2:00 2 o'clock
7) 8:00 8 o'clock 8) 6:00 6 o'clock 9) 7:00 7 o'clock 10) 11:00 11 o'clock 11) 4:00 4 o'clock 12) 12:00 12 o'clock

Time – o'clock (2)

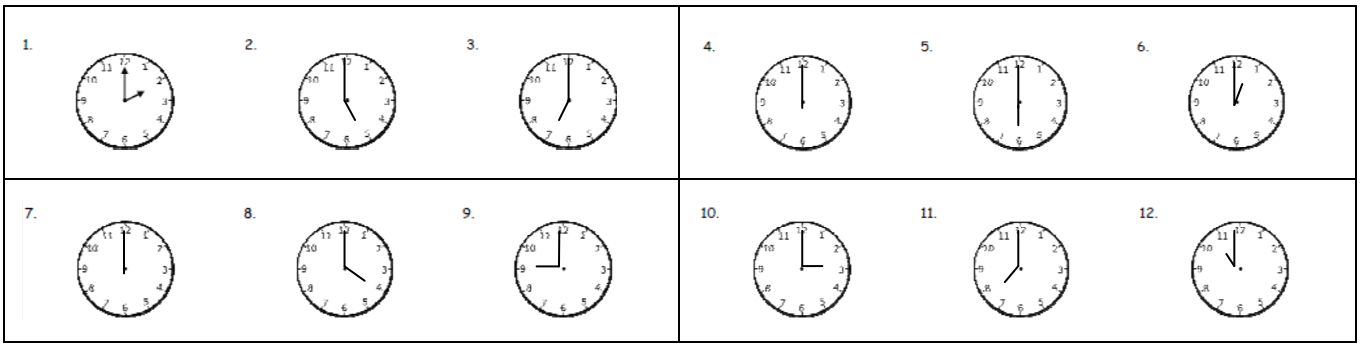

Time – half past (1)

1) 3:30 half past 3 2) 1:30 half past 3 3) 7:30 half past 7 4) 10:30 half past 10 5) 9:30 half past 9 6) 3:30 half past 3
7) 8:30 half past 8 8) 11:30 half past 11 9) 6:30 half past 6 10) 5:30 half past 5 11) 12:30 half past 12 12) 1:30 half past 1

Time – half past (2)

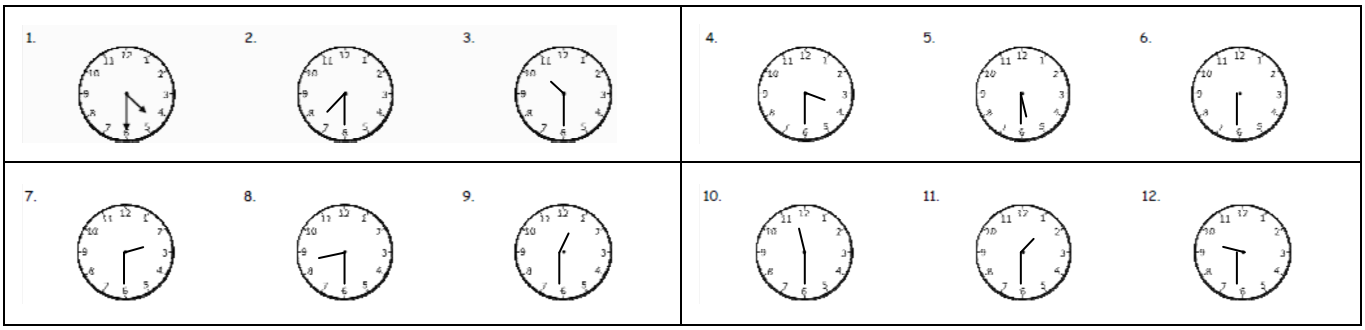

Time – quarter past (1)

1) 4:15 quarter past 4 2) 2:15 quarter past 2 3) 7:15 quarter past 7 4) 10:15 quarter past 10
5) 11:15 quarter past 11 6) 8:15 quarter past 8 7) 12:15 quarter past 12 8) 3:15 quarter past 3
9) 5:15 quarter past 5 10) 6:15 quarter past 6 11) 1:15 quarter past 1 12) 9:15 quarter past 9

Time – quarter past (2)

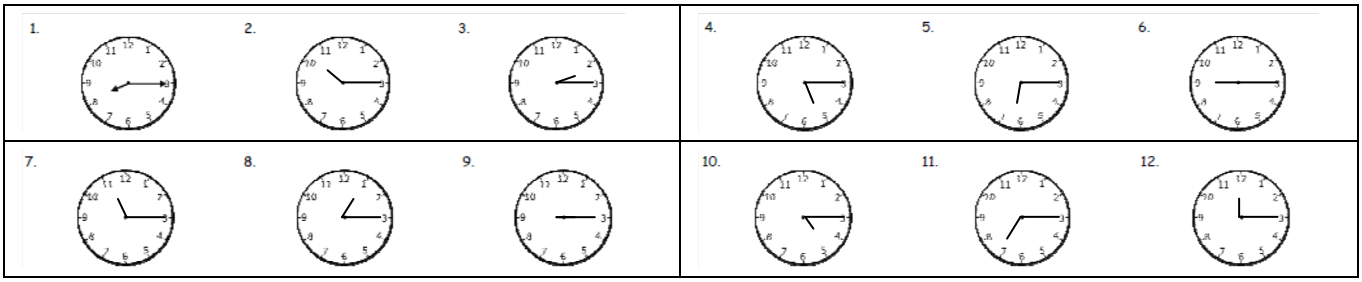

Time – quarter to (1)

1) 6:45 quarter to 7 2) 3:45 quarter to 4 3) 5:45 quarter to 6 4) 2:45 quarter to 3
5) 11:45 quarter to 12 6) 9:45 quarter to 10 7) 10:45 quarter to 11 8) 7:45 quarter to 8
9) 12:45 quarter to 1 10) 8:45 quarter to 9 11) 1:45 quarter to 2 12) 4:45 quarter to 5

Time – quarter to (2)

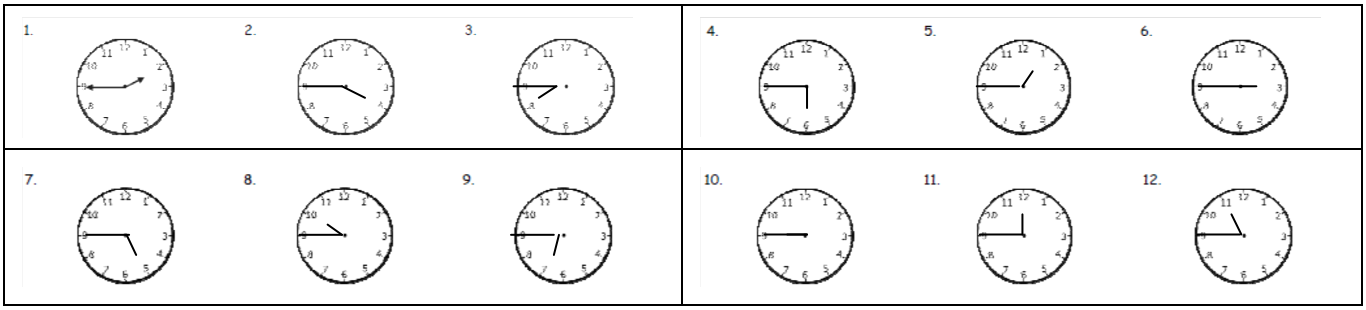

Time – quarter past, half past, quarter to (1)

1) 7:30 half past 7
2) 2:30 half past 2
3) 10:15 quarter past 10
4) 4:15 quarter past 4
5) 11:45 quarter to 12
6) 4:45 quarter to 5
7) 12:30 half past 12
8) 6:45 quarter to 7
9) 10:30 half past 10
10) 6:15 quarter past 6
11) 7:45 quarter to 8
12) 9:30 half past 9

Time – quarter past, half past, quarter to (2)

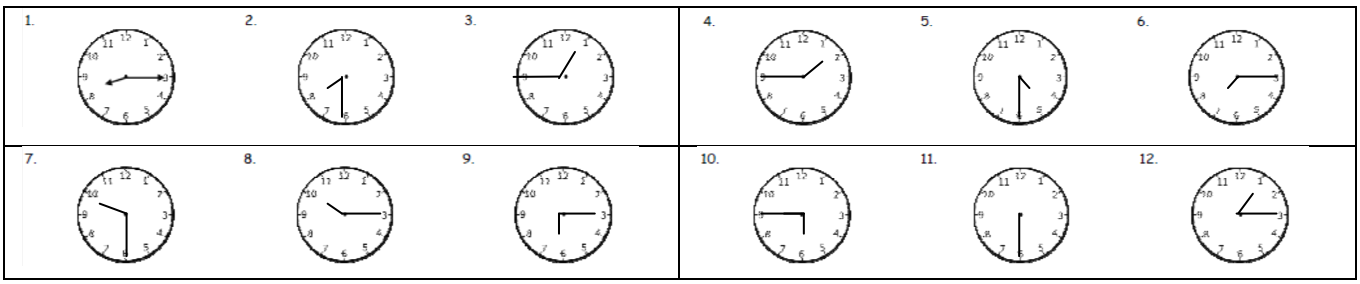

Time – quarter past, half past, quarter to (3)

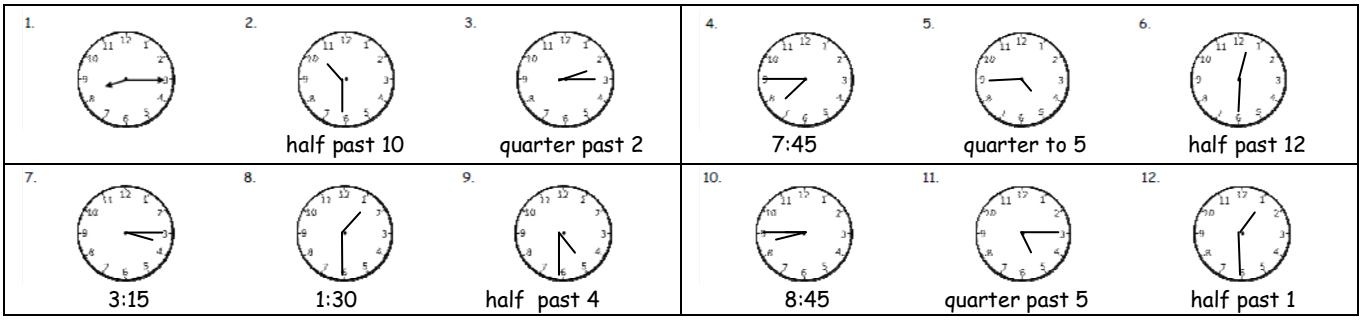